ECE 342: Electronic Circuits **Summer 2025**
Problem Set #4 **Professor Schutt-Aine**
Due Date: 5pm, Tue July 8

1.

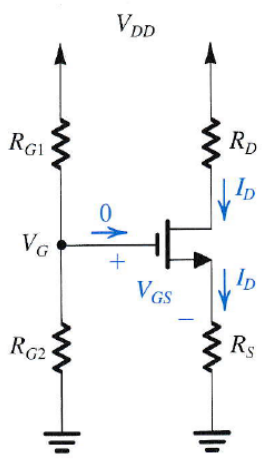

Consider the classical biasing scheme shown, using a 15 V supply. For the MOSFET, $V_t = 1.2$V, $\lambda = 0$, $k_n' = 80$ μA/V^2. $W = 240$ μm, and $L = 6$ μm. Arrange that the drain current is 2 mA, with about one-third of the supply voltage across each of R_S and R_D. Use 22 MΩ for the larger of R_{G1} and R_{G2}. What are the values of R_{G1}, R_{G2}, R_S, and R_D that you have chosen? Specify them to two significant digits. For your design, how far is the drain voltage from the edge of saturation?

2.

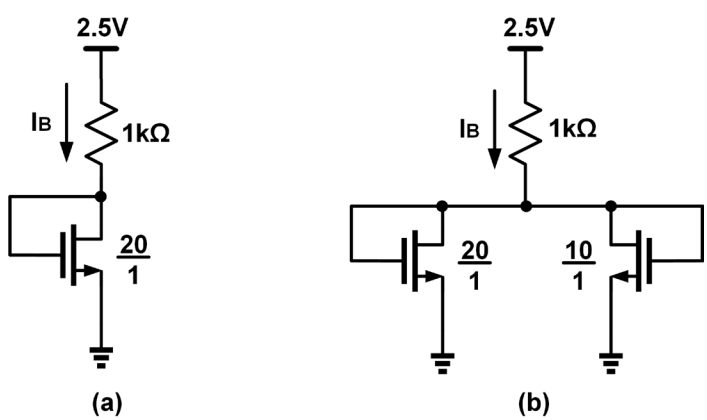

Given $\mu_n C_{ox} = 0.1$mA/V^2 and $V_t = 1$V Determine the current I_B in the circuits shown in figure below. Note that the fractions next to transistors represent W/L

3.

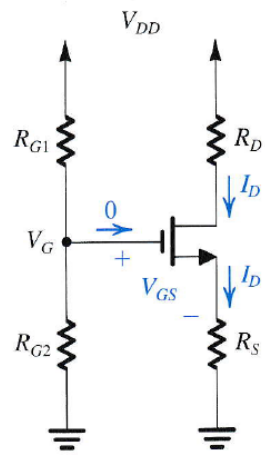

An enhancement NMOS transistor is connected in the bias circuit shown , with $V_G = 4$V and $R_S = 1$ kΩ . The transistor has $V_t = 2$V and $k_n'(W/L) = 2$ mA/V^2. What bias current results? If a

transistor for which $k_n'(W/L)$ is 50% higher is used, what is the resulting percentage increase in I_D?

4.

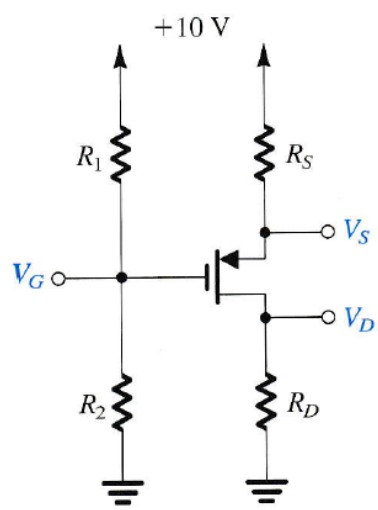

Design the circuit shown below so that the transistor operates in saturation with V_D biased 1 V from the edge of the triode region, with I_D = 1 mA and V_D = 3 V for each of the following two devices (use a 10-μA current in the voltage divider):

(a)$|V_t|$ = 1 V and $k_p'W/L$= 0.5 mA/V^2

(b)$|V_t|$ = 2 V and $k_p'W/L$= 1.25 mA/V^2

For each case, specify the values of V_G, V_D, V_S, R_1, R_2, R_S and R_D.

5.

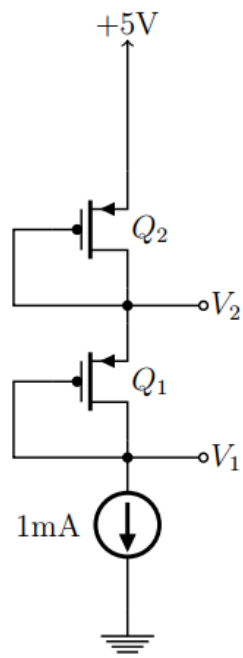

In the circuit below, find the unknown node voltages V_1 and V_2, given V_{tp}=-1V, $k_p'W/L$ =1mA/V^2, and λ=0 for all transistors.